Add or subtract? 2

Circle **+** or **−** to show how you would find the answer.
Write a number sentence to show each problem.

1

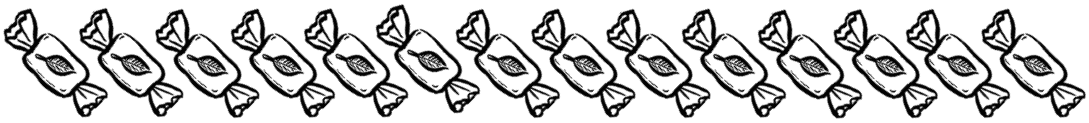

Sara had 14 mint lollies. She ate 9. How many lollies are left?

+ or **−** ☐ ☐ ☐ **=** ☐

2

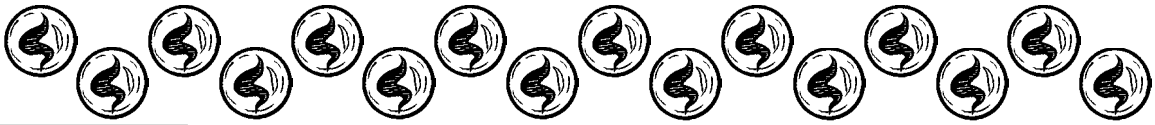

Donna had 16 marbles. She lost 7 in a game.
How many marbles does she have now?

+ or **−** ☐ ☐ ☐ **=** ☐

3

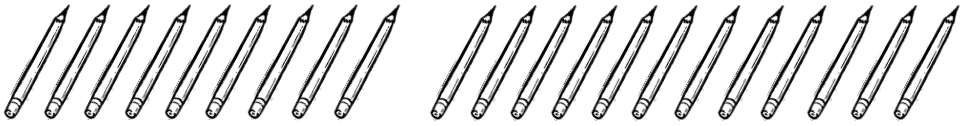

Emmy had 9 pencils. Her mum gave her 12 more.
How many pencils does she have now?

+ or **−** ☐ ☐ ☐ **=** ☐

4

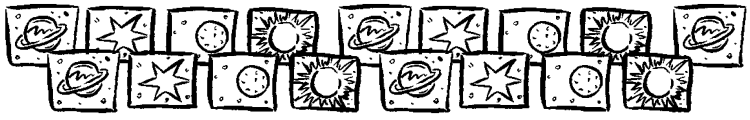

Simon had 17 stickers. He gave 8 to his sister.
How many stickers does he have now?

+ or **−** ☐ ☐ ☐ **=** ☐

5

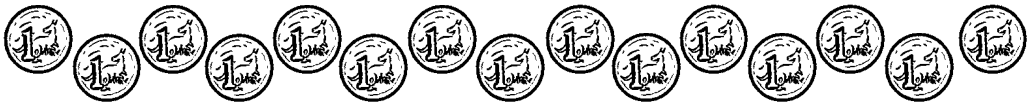

Paula went to the camp with $15. When she came home she had $6.
How much did she spend at the camp?

+ or **−** ☐ ☐ ☐ **=** ☐

Copyright © Pearson Australia (a division of Pearson Australia Group Pty Ltd) – Primary Maths Worksheet Searcher

Add or subtract? 2 answers

Circle **+** or **−** to show how you would find the answer.
Write a number sentence to show each problem.

1

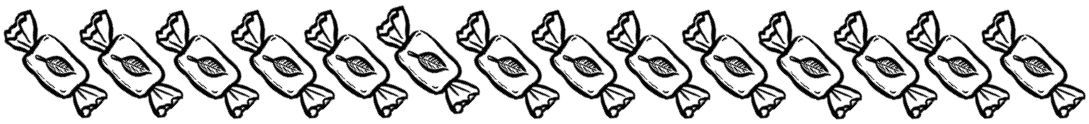

Sara had 14 mint lollies. She ate 9. How many lollies are left?

+ or **−**	14	-	9	=	5

2

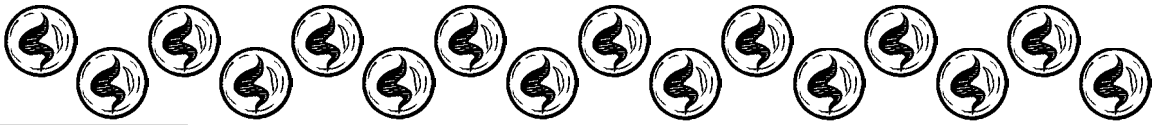

Donna had 16 marbles. She lost 7 in a game.
How many marbles does she have now?

+ or **−**	16	-	7	=	9

3

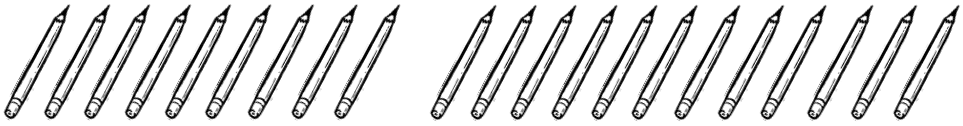

Emmy had 9 pencils. Her mum gave her 12 more.
How many pencils does she have now?

+ or **−**	9	+	12	=	21

4

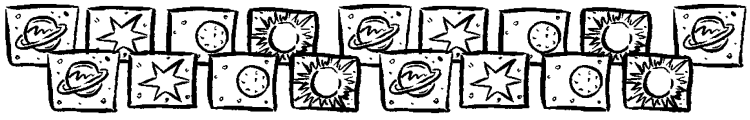

Simon had 17 stickers. He gave 8 to his sister.
How many stickers does he have now?

+ or **−**	17	-	8	=	9

5

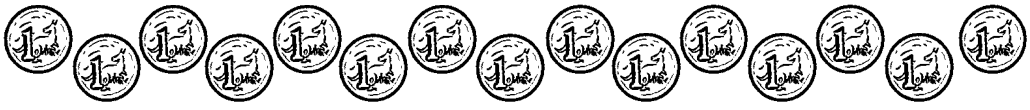

Paula went to the camp with $15. When she came home she had $6.
How much did she spend at the camp?

+ or **−**	15	-	6	=	9

Copyright © Pearson Australia (a division of Pearson Australia Group Pty Ltd) – Primary Maths Worksheet Searcher